73 Découvrir le nombre 1 000

Feuille de recherche

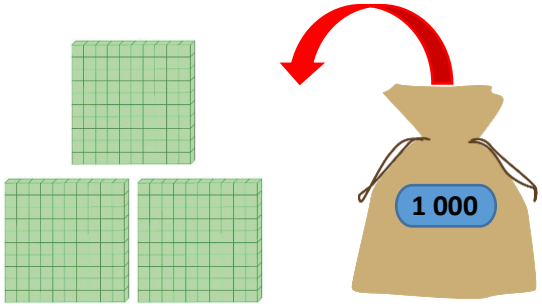

300 + ... = 1 000

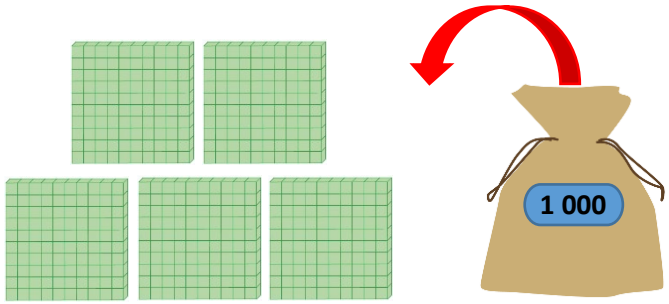

500 + ... = 1 000

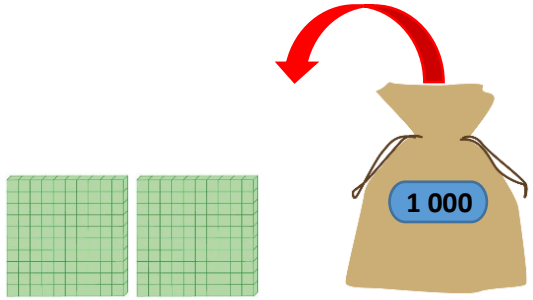

200 + ... = 1 000

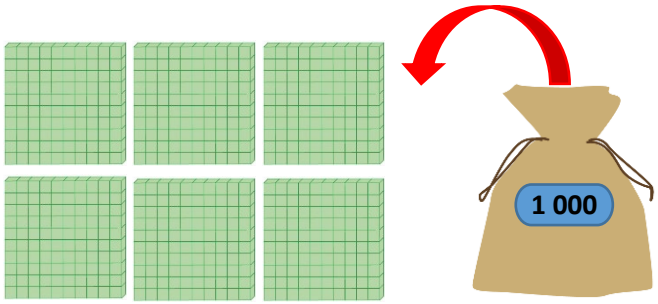

600 + ... = 1 000

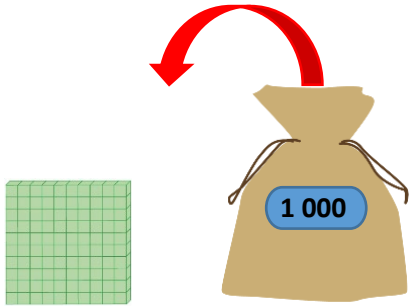

100 + ... = 1 000

© Bordas/SEJER, 2023