14 Compléter des additions à trou jusqu'à 10

Feuille de recherche de l'élève

Enveloppe A
5 cartes

2 + ... = 5

Enveloppe B
3 cartes

1 + ... = 3

Enveloppe C
4 cartes

1 + ... = 4

Enveloppe D
6 cartes

2 + ... = 6

© Bordas/SEJER, 2023 - © Oran Tantapakul / Adobe Stock

14 Compléter des additions à trou jusqu'à 10

© Bordas/SEJER, 2023 - © Oran Tantapakul / Adobe Stock